Name_____

Math
Addition: 1 – 9

Look at the number of fish in each group. Read the numbers. Write the sum on the line. The first one has been done for you.

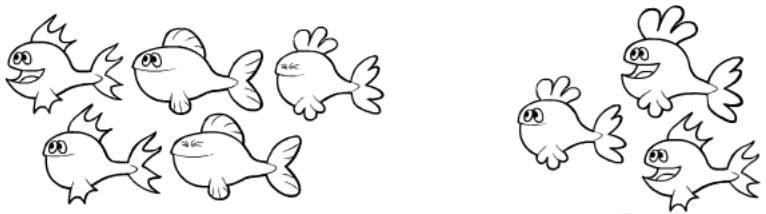

5 + 3 = 8

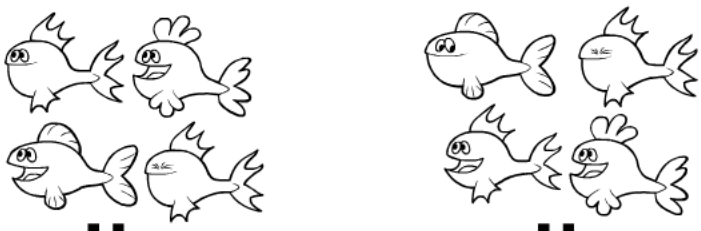

4 + 4 = _____

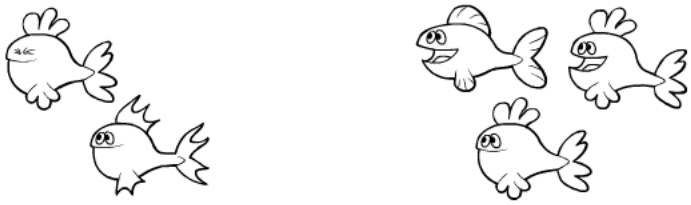

2 + 3 = _____

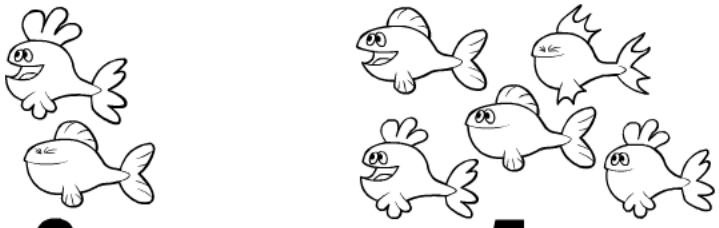

2 + 5 = _____

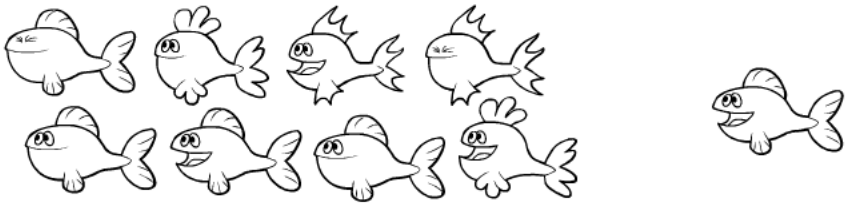

8 + 1 = _____

ABCmouse.com®

© Age of Learning, Inc. All rights reserved. Do not remove or alter this legal notice.
This ABCmouse.com printable may be reproduced for home or educational, noncommercial purposes only.

abcmouse.com/printables