Name_____

Addition
Adding Within 20

Put the correct number of dots for the sum in the ten-frames below the space for the sum. Then write the number for the sum.

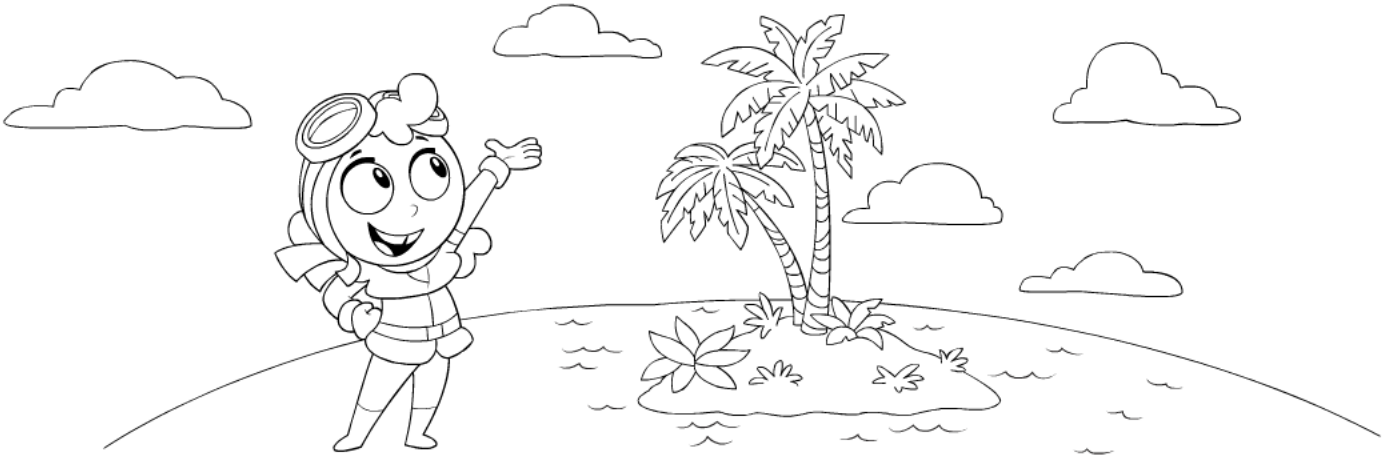

10 + 4 = _____

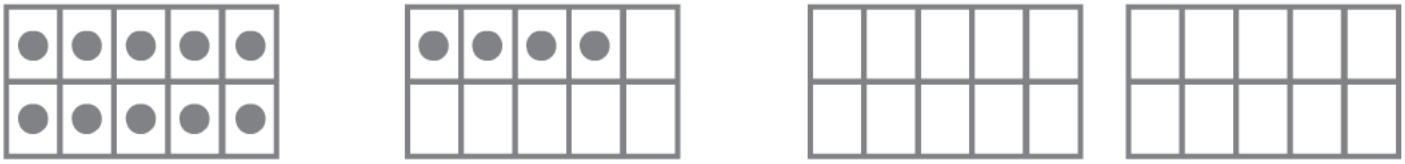

6 + 5 = _____

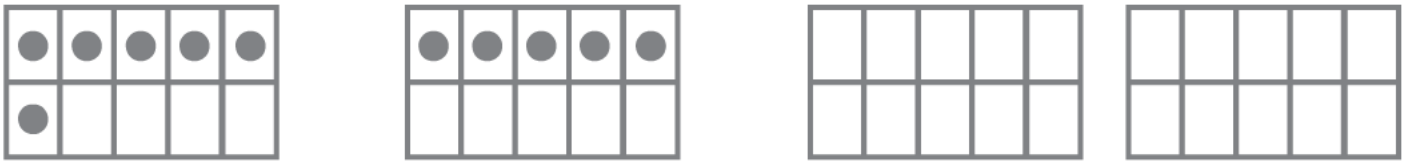

8 + 5 = _____

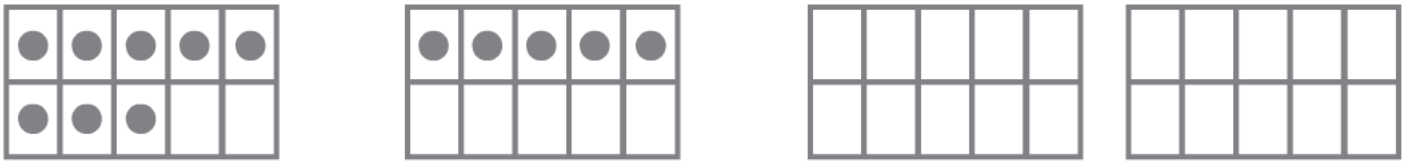

9 + 7 = _____

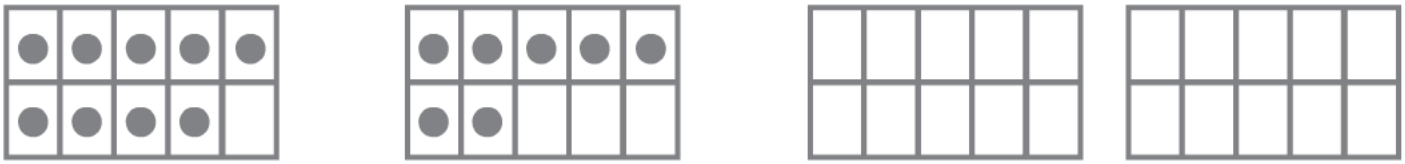

ABCmouse.com®

© Age of Learning, Inc. All rights reserved. Do not remove or alter this legal notice.
This ABCmouse.com printable may be reproduced for home or educational, noncommercial purposes only.

abcmouse.com/printables